Student Name: _____ Score:

Fun with Shapes and Fractions

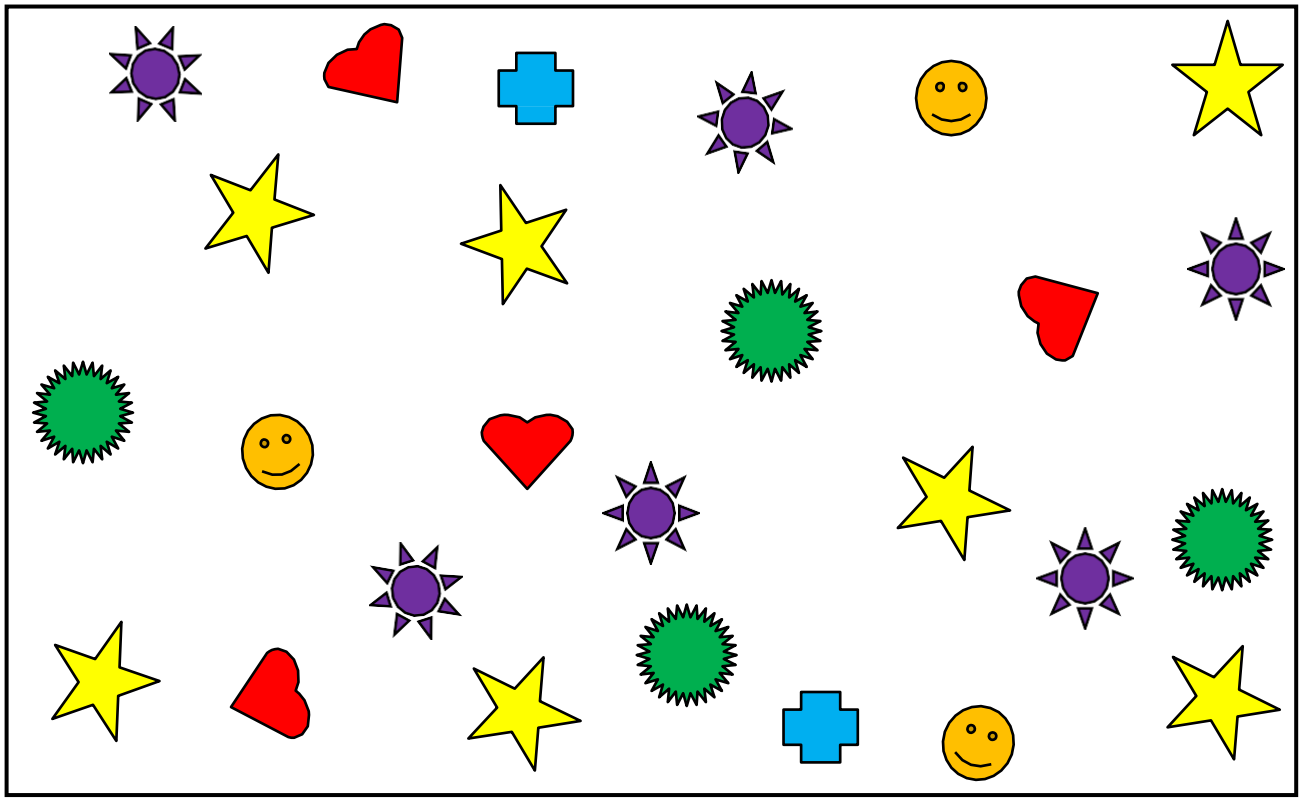

Total Shapes _____

What fraction of shapes are ★? _____

What fraction of shapes are ✹? _____

What fraction of shapes are red? _____

What fraction of shapes are not purple? _____

What fraction of shapes are not green? _____

What fraction of shapes are blue? _____

What fraction of shapes are ☺? _____

What fraction of shapes are ☀? _____

Student Name: _____ Score:

Answer key

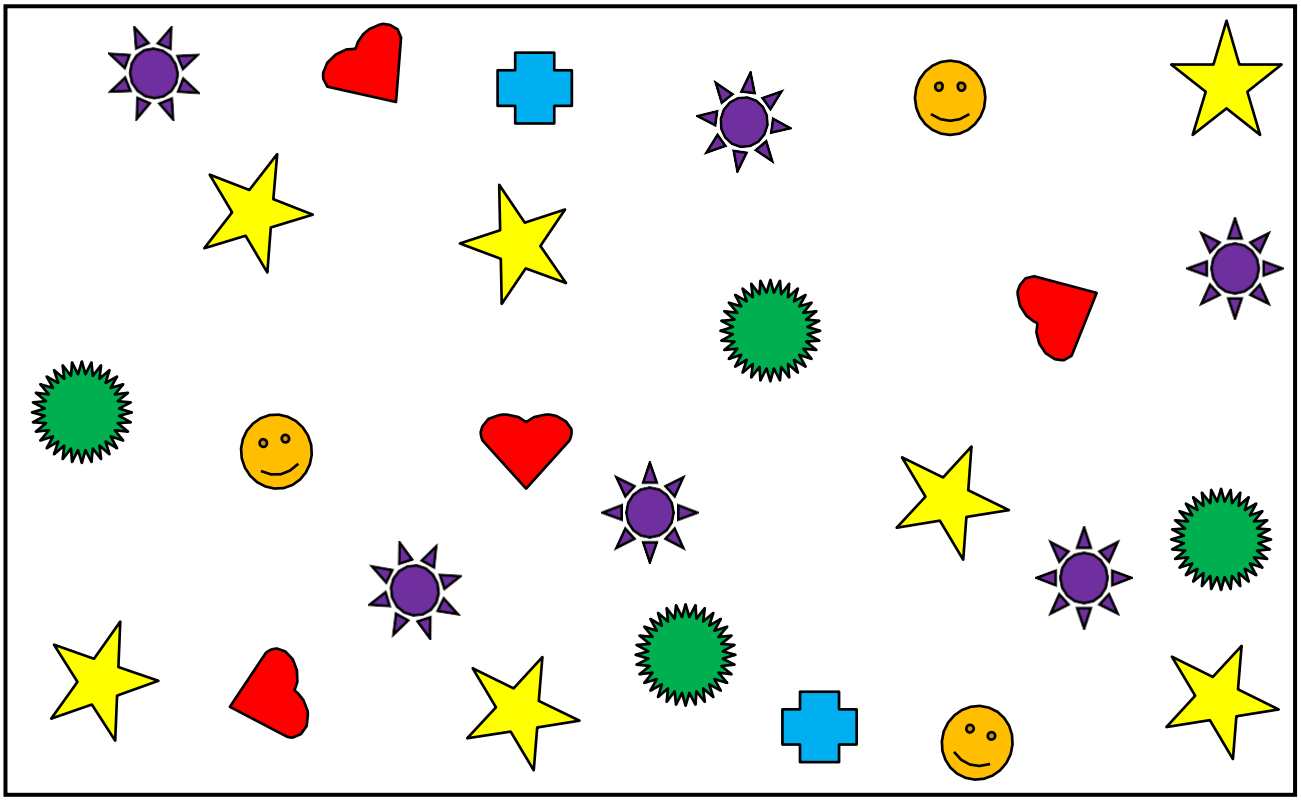

Total Shapes 26

What fraction of shapes are ? $\frac{7}{26}$

What fraction of shapes are ? $\frac{4}{26}$

What fraction of shapes are red? $\frac{4}{26}$

What fraction of shapes are not purple? $\frac{20}{26}$

What fraction of shapes are not green? $\frac{22}{26}$

What fraction of shapes are blue? $\frac{2}{26}$

What fraction of shapes are ? $\frac{3}{26}$

What fraction of shapes are ? $\frac{6}{26}$