Name : _____

Single Turn: Clockwise & Counterclockwise

Sheet 1

1)

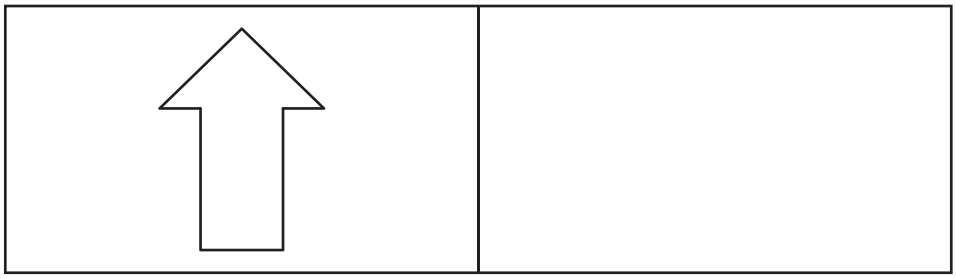

Turn the shape a quarter turn clockwise.

2)

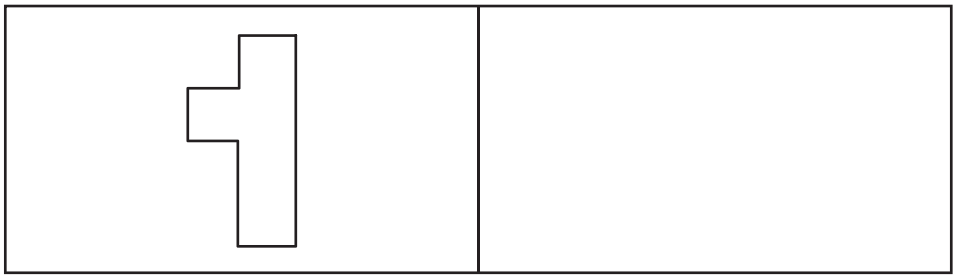

Turn the shape a half turn counterclockwise.

3)

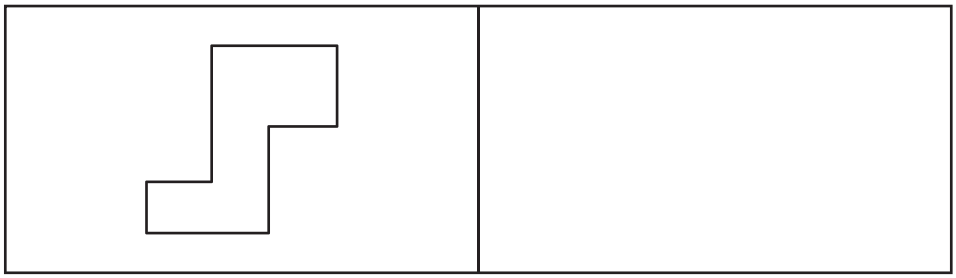

Turn the shape a quarter turn counterclockwise.

4)

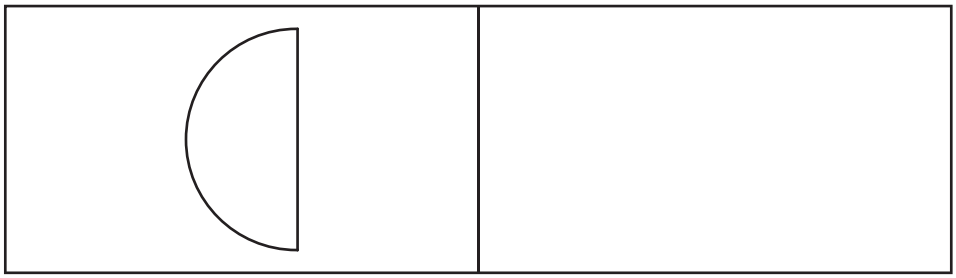

Turn the shape a half turn clockwise.

5)

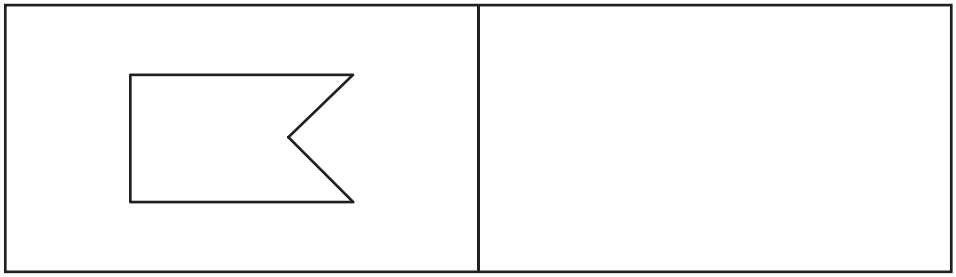

Turn the shape a quarter turn counterclockwise.

Name : _____

Answer key

Sheet 1

Single Turn: Clockwise & Counterclockwise

1)

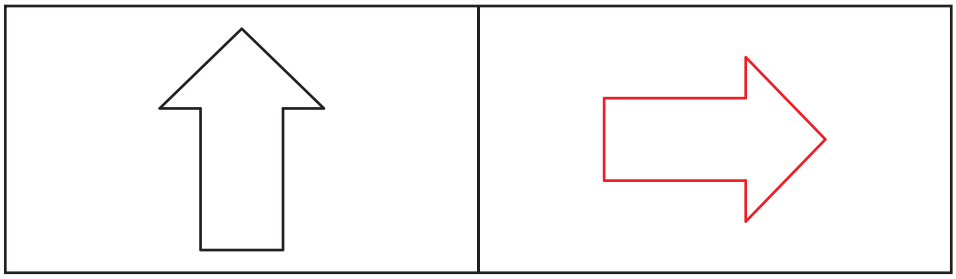

Turn the shape a quarter turn clockwise.

2)

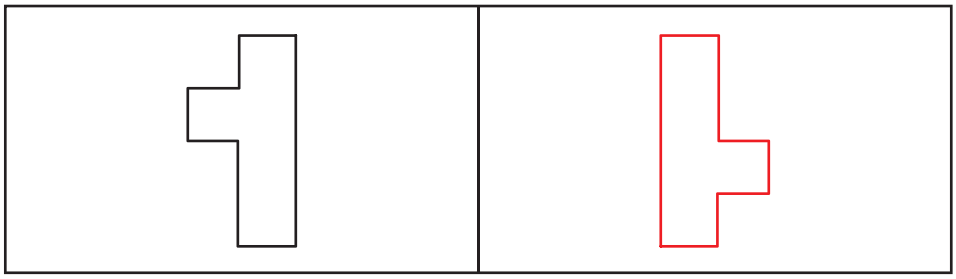

Turn the shape a half turn counterclockwise.

3)

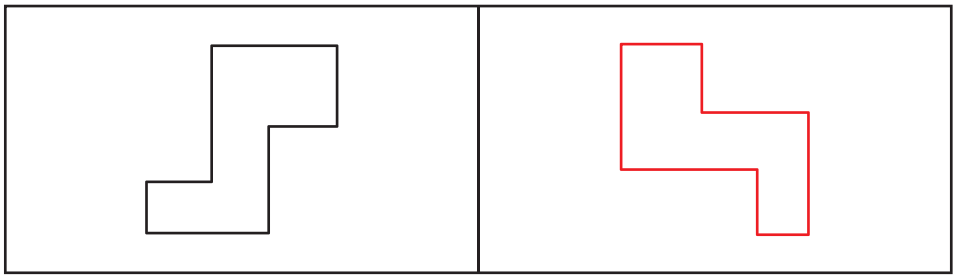

Turn the shape a quarter turn counterclockwise.

4)

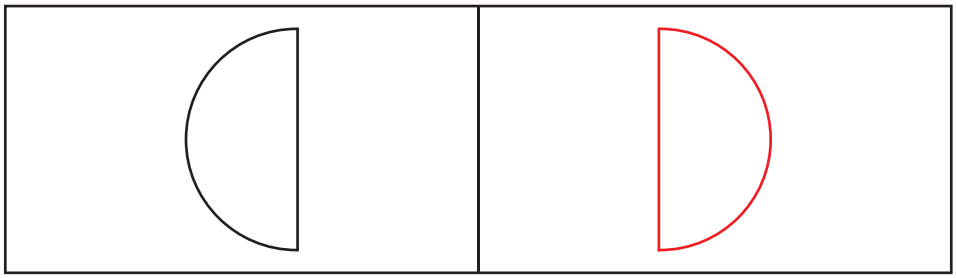

Turn the shape a half turn clockwise.

5)

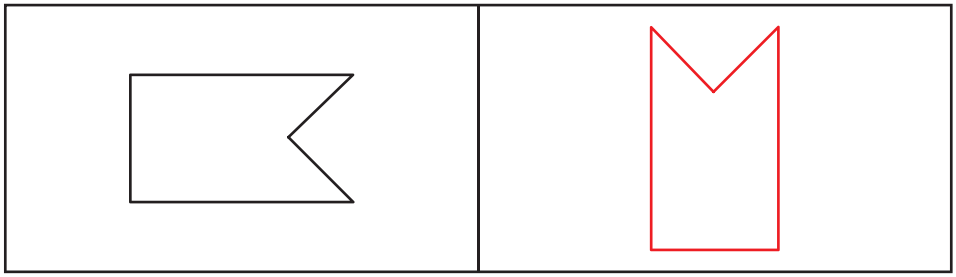

Turn the shape a quarter turn counterclockwise.